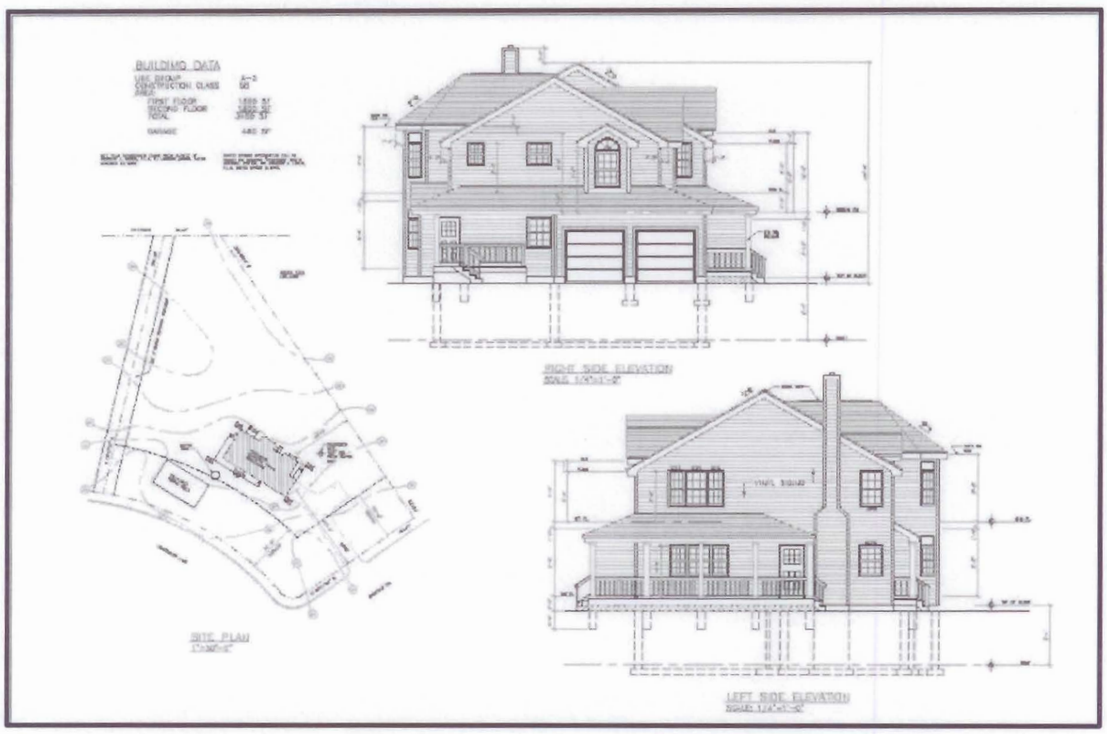

Kyle Monk
Morris Community High School
Drafting CADD - 2
Spring 2014

PORTFOLIO CHECKLIST NAME Kyle Monk

SEMESTER: SPR FALL (CIRCLE ONE) CADD 2 DATE 5/20/2014

Portfolio Specifications: **(Fill in your name, class, and date, and include this sheet as the 2nd page of your portfolio when turning it in).**

The purpose of the portfolio is to present your work in an attractive, professional-looking format that will enhance your prospects during a job interview.

WORK TO INCLUDE:

- Include a minimum of **10 drawings** of your best work of the semester.
- Include a minimum of **5 drawings** selected by you from the Bonus drawings.
- Assignments that were not perfectly completed should be revised and corrected.
- All assignments must be finished, including title block and **dimensions.**
- **Include this sheet after the title page!**

TITLE PAGE: Create a title page. You may use borders, hatching, etc. but keep it legible. Minimum text height is 3/8 inch. You can use color to enhance your title page if you want. Include on the Title Page: **Your name, the school name, the course name, and the semester and year.**

BINDING: Portfolios must be bound with soft-cover. Arrange pages so that A-size sheets are read from the right side (bound along the top) and B-size sheets are read from the bottom (bound along the left edge and z-folded to fit in the binder).

- **Acceptable bindings:** Soft cover binder or soft cover binder with comb binding. Do not use plastic sheet covers
- **Not acceptable bindings:** loose pages, stapled, pocket or 3 ring binders. These types of bindings will be returned un-graded.

ORGANIZATION: Drawings are to be arranged in order of difficulty from most complicated (in front of portfolio) to least complicated (placed in the back of your portfolio).

----------Do not write below this line----------

SPECIFICATION/TASK/SKILL	POINTS POSSIBLE	POINTS EARNED	COMMENTS
Title Page with name/class/details	15	15	
Number of drawings ≥ **15**	60	60	
Organized in order of difficulty	15	15	
Drawings corrected/edited to your advantage	15	11	Some not Corrected
All drawings have been dimensioned	20	17	Missing Dims
Total Possible Points	125	118	
Points deducted during Final Critique			
TOTAL POINTS		118	

REV.	DATE:	DESCRIPTION
1		
2		

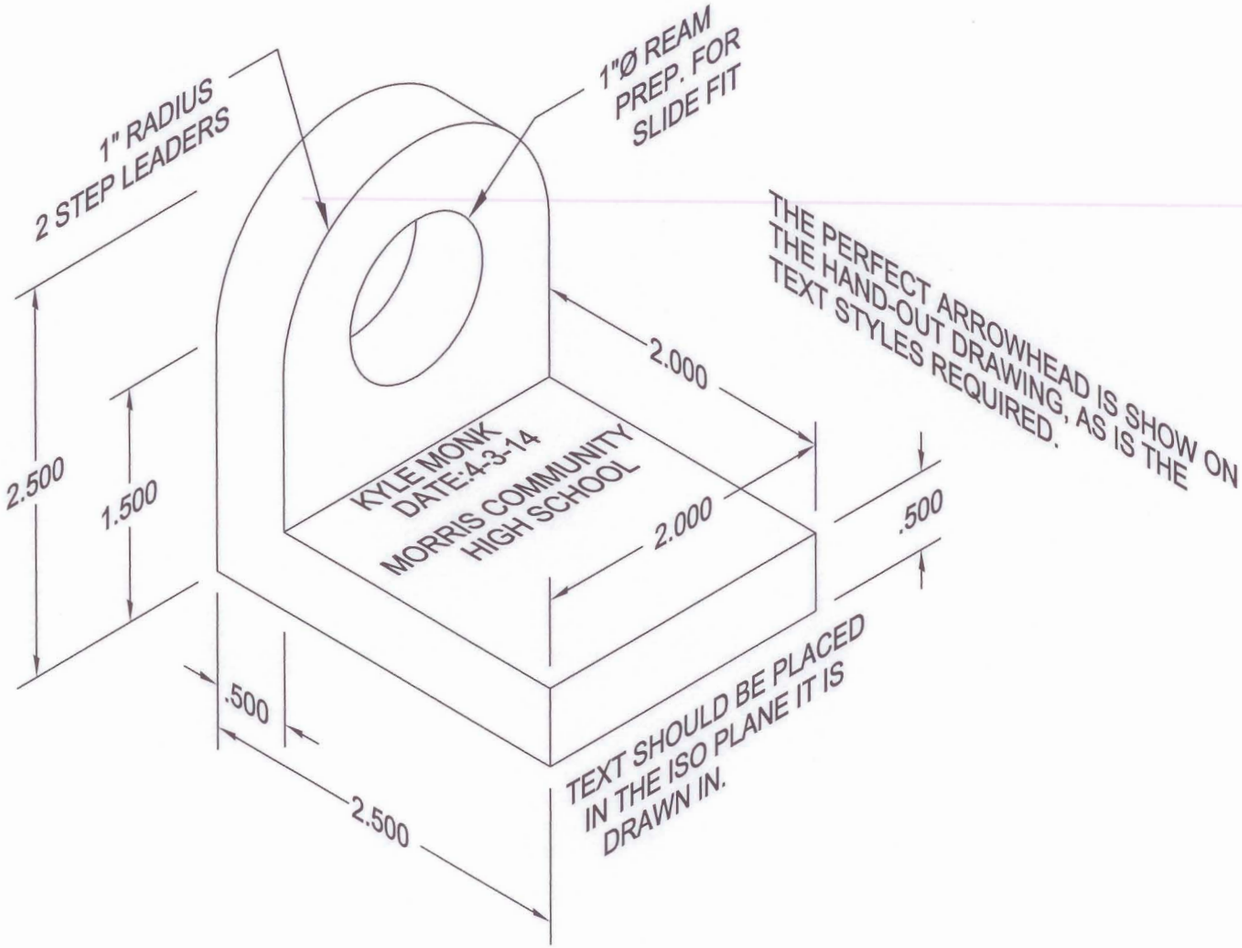

THE PERFECT ARROWHEAD IS SHOW ON THE HAND-OUT DRAWING, AS IS THE TEXT STYLES REQUIRED.

MORRIS COMMUNITY HIGH SCHOOL		TITLE: DRAWING NAME	DWG NO. PO3-13.DWG	
SCALE: 1=1	DATE: 4/3/14	DRAWN BY: KYLE MONK	GRADE:	REV. 0

REV.	DATE:	DESCRIPTION
1		
2		

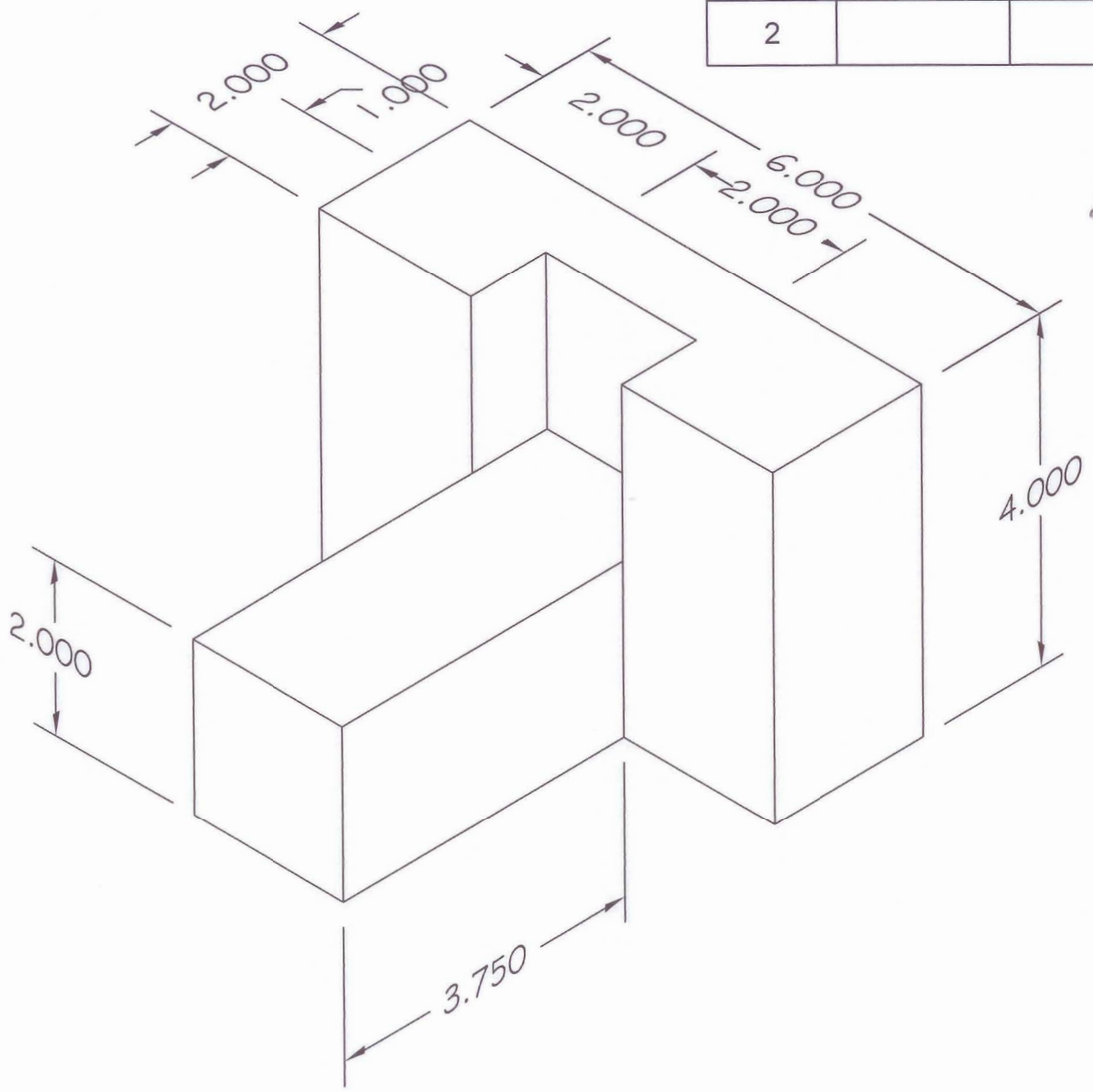

Dim Style incorrect

MORRIS COMMUNITY HIGH SCHOOL		TITLE: ISOMETRIC NO.1	DWG NO.ISO1.DWG	
SCALE: 2=1	DATE: 3/31/14	DRAWN BY: KYLE MONK	GRADE:	REV. 0

REV.	DATE:	DESCRIPTION
1		
2		

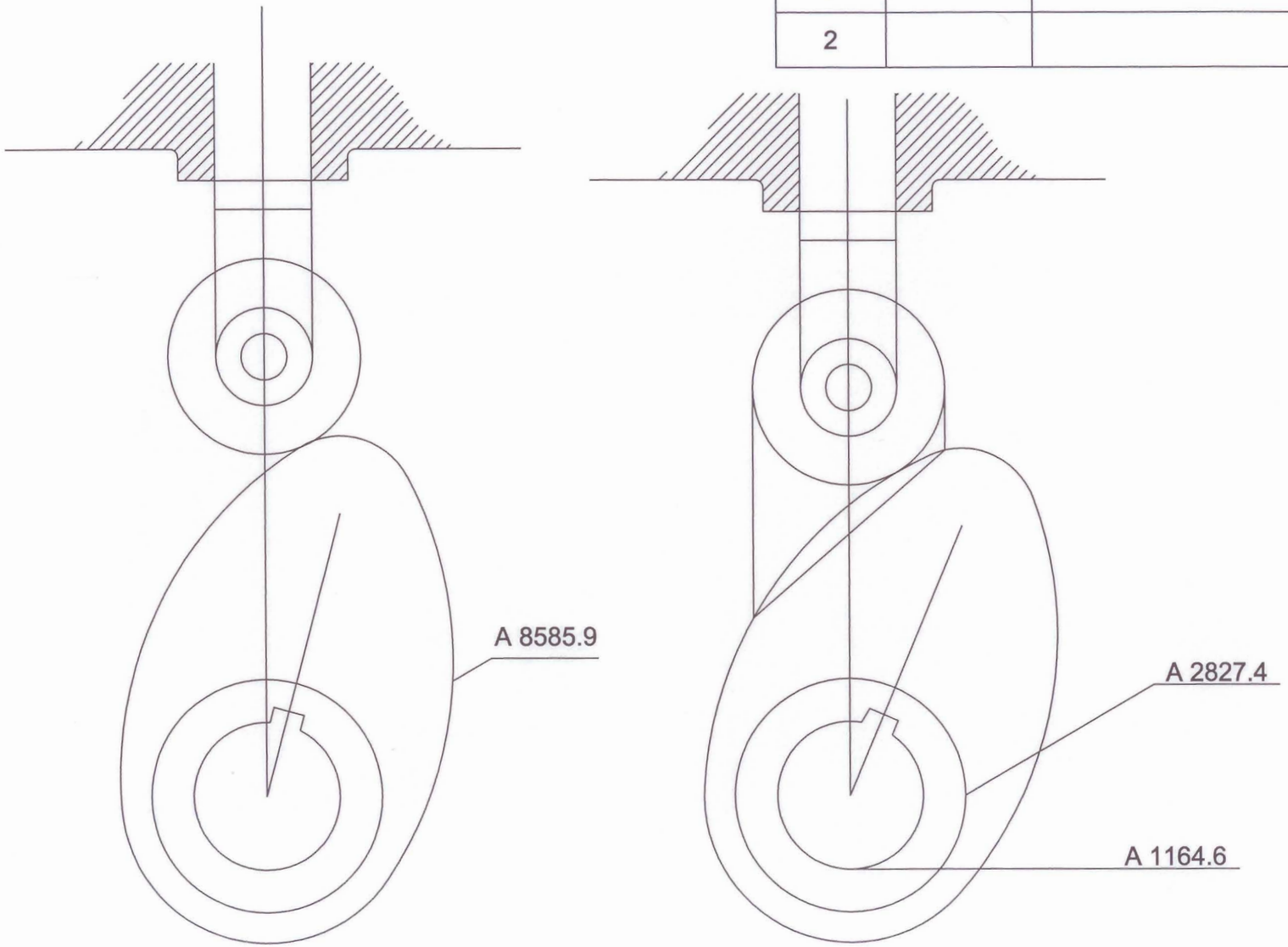

MORRIS COMMUNITY HIGH SCHOOL		TITLE: CAM LOBE	DWG NO. PO3-13.DWG	
SCALE: 1=1	DATE: 1/17/14	DRAWN BY: KYLE MONK	GRADE:	REV. 0

REV.	DATE:	DESCRIPTION
1		
2		

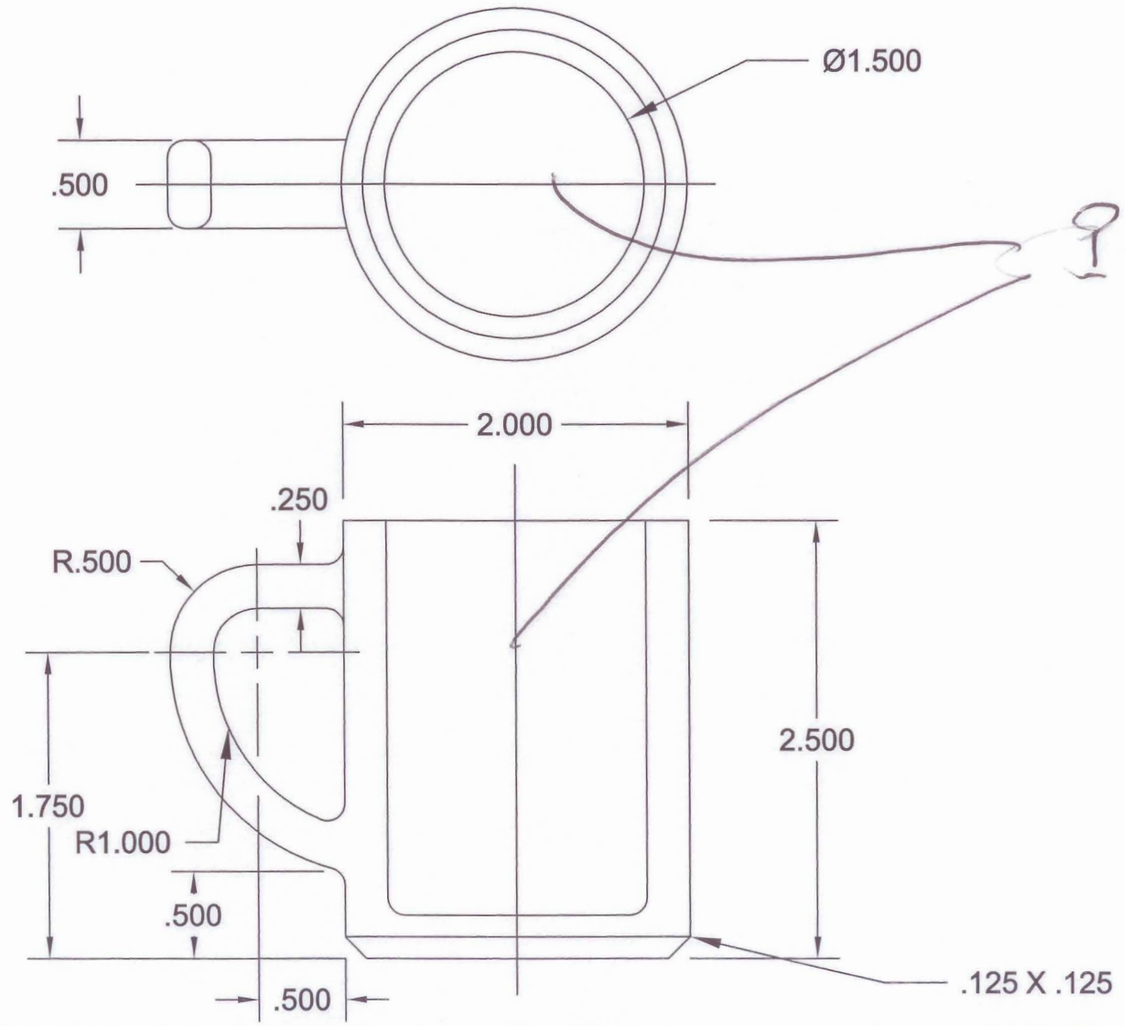

MORRIS COMMUNITY HIGH SCHOOL		TITLE: COFFEE MUG	DWG NO. B101-12.DWG	
SCALE: 1=1	DATE: 2/6/14	DRAWN BY: KYLE MONK	GRADE:	REV. 0

REV.	DATE:	DESCRIPTION
1		
2		

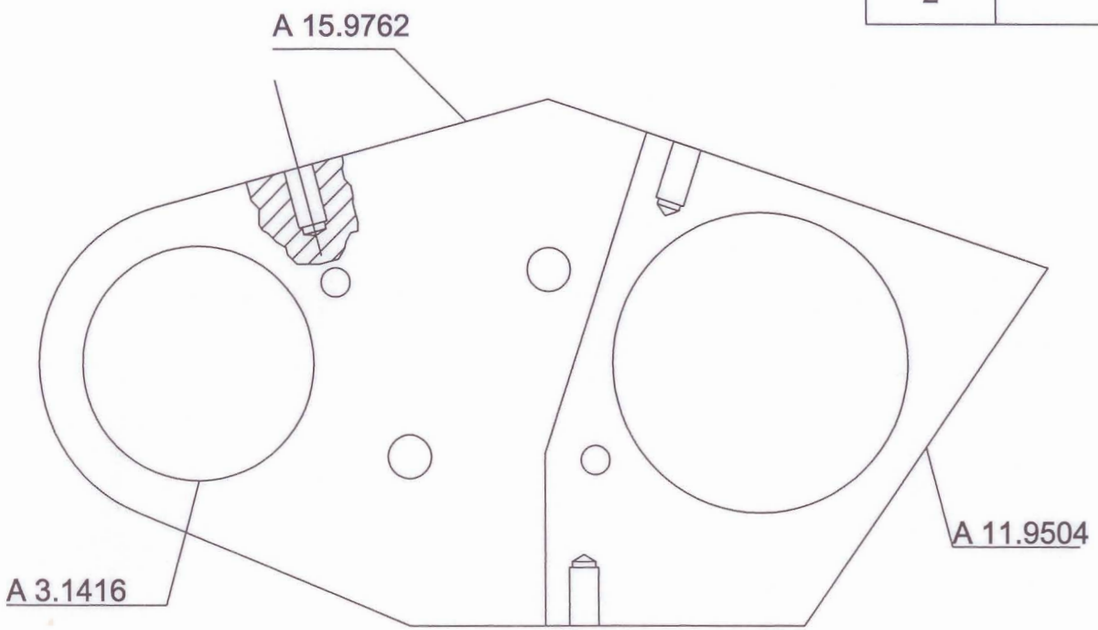

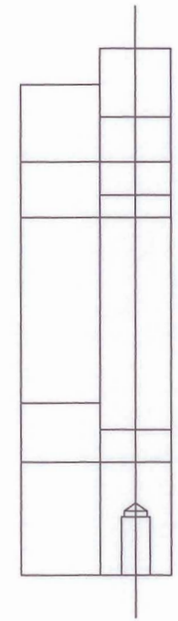

MORRIS COMMUNITY HIGH SCHOOL		TITLE: FINAL EXAM	DWG NO. PO3-13.DWG	
SCALE: 1=1.5	DATE: 1/16/14	DRAWN BY: KYLE MONK	GRADE:	REV. 0

REV.	DATE:	DESCRIPTION
1		
2		

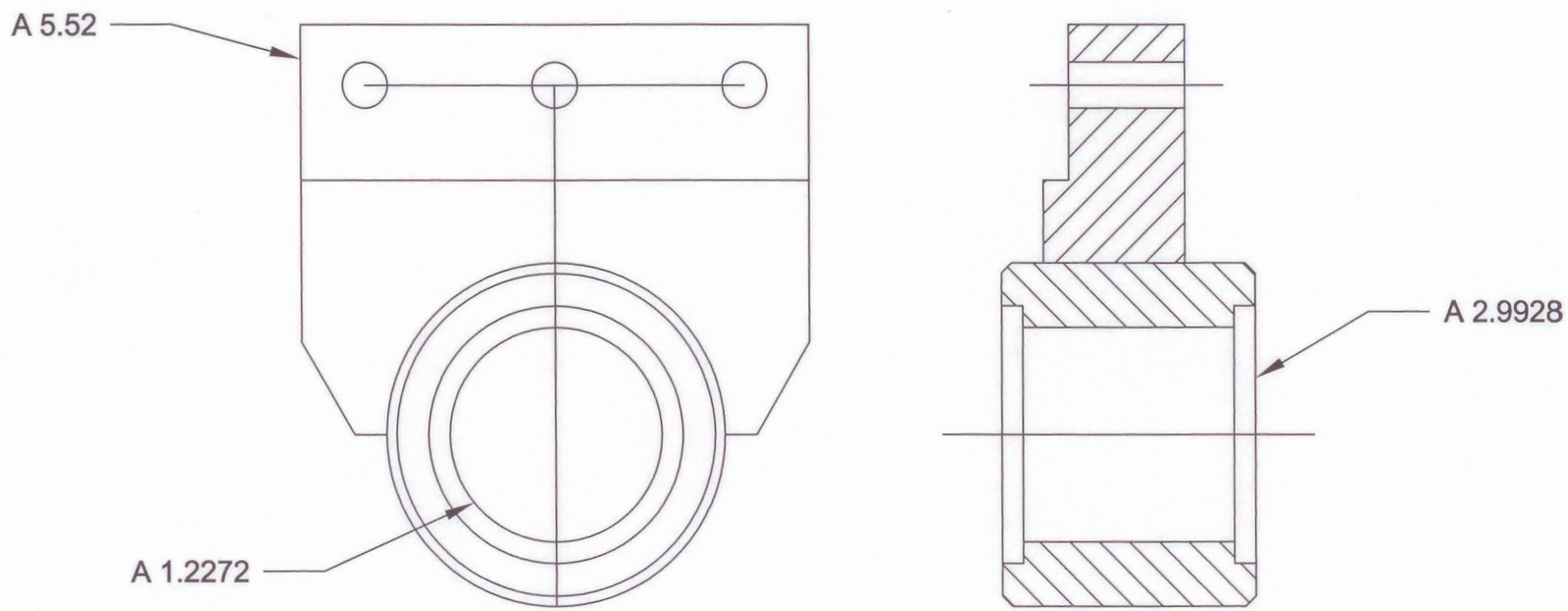

MORRIS COMMUNITY HIGH SCHOOL		TITLE: CROSS-SECTIONAL	DWG NO. PO3-13.DWG	
SCALE: 1=1	DATE: 1/14/14	DRAWN BY: KYLE MONK	GRADE:	REV. 0

REV.	DATE:	DESCRIPTION
1		
2		

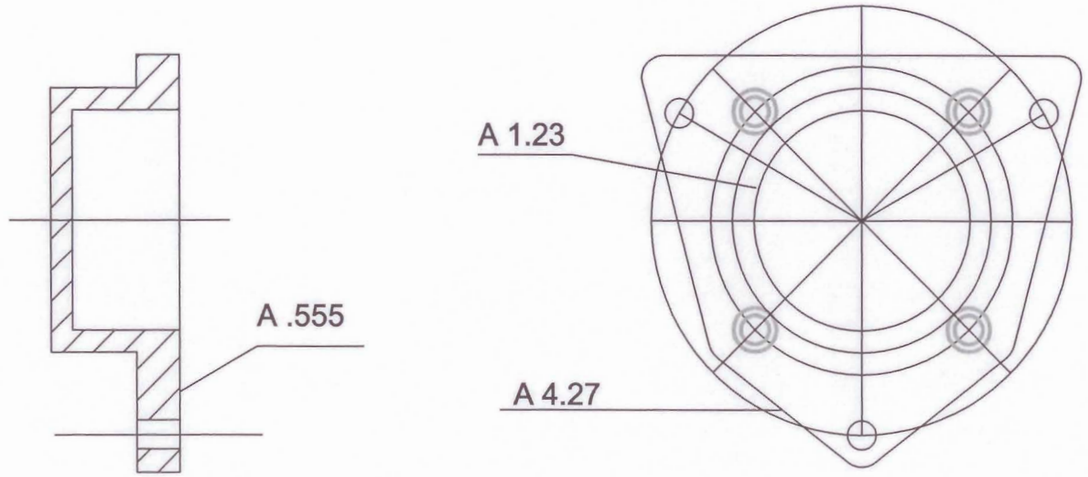

MORRIS COMMUNITY HIGH SCHOOL		TITLE: FIGURE 7-19	DWG NO. PO3-13.DWG	
SCALE: 1=1	DATE: 1/15/14	DRAWN BY: KYLE MONK	GRADE:	REV. 0

REV.	DATE:	DESCRIPTION
1		
2		

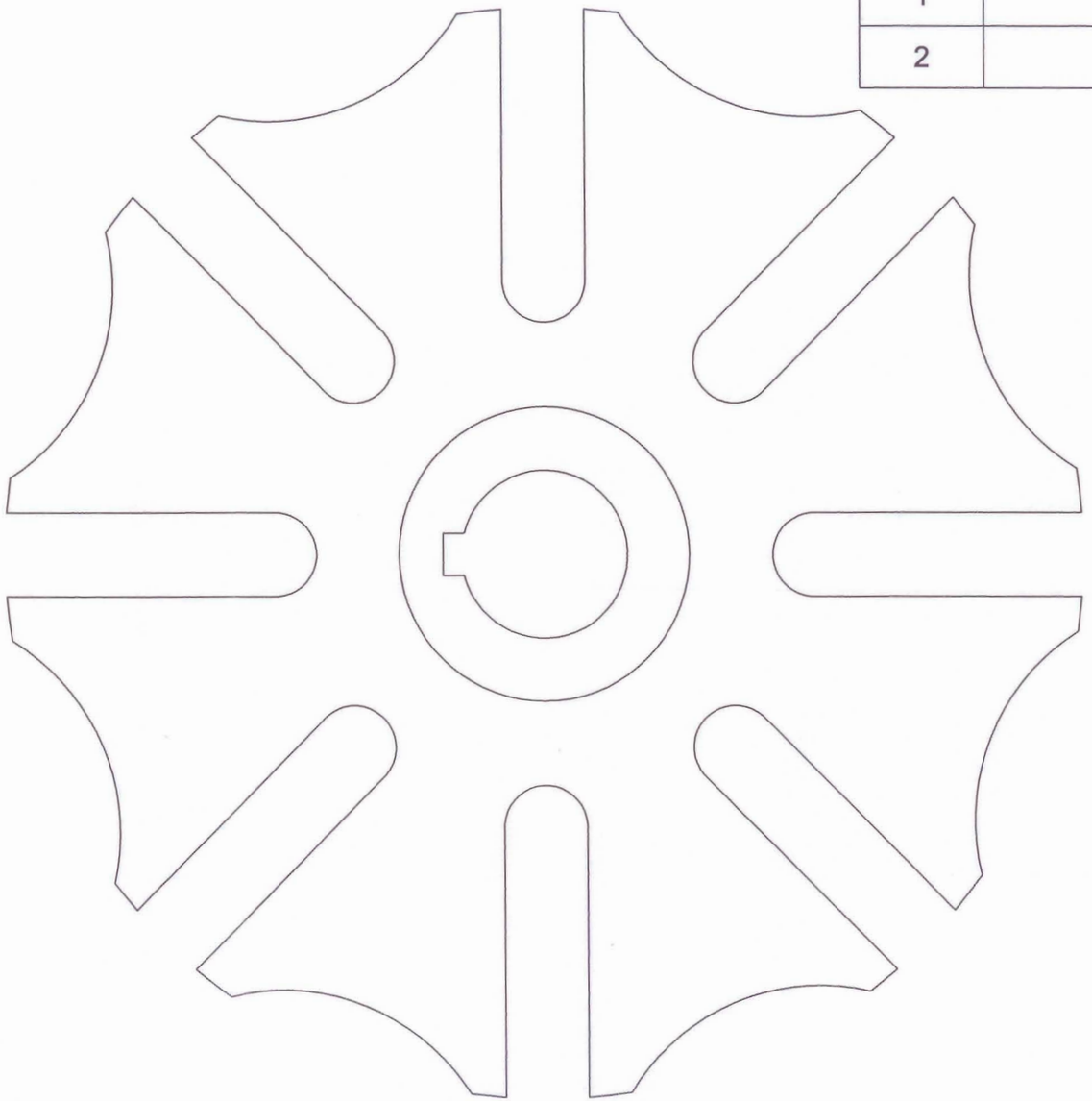

TO DRAW THIS DRAWING QUICKER AND EASIER, DRAW ONE OF THE PARTS OF THE BLADE THEN USE THE ARRAY COMMAND. THEN PICK THE POLOR ARRAY SET IT UP SO THAT THE BLADE IS COMPLETE ALL THE WAY AROUND.

No Dims

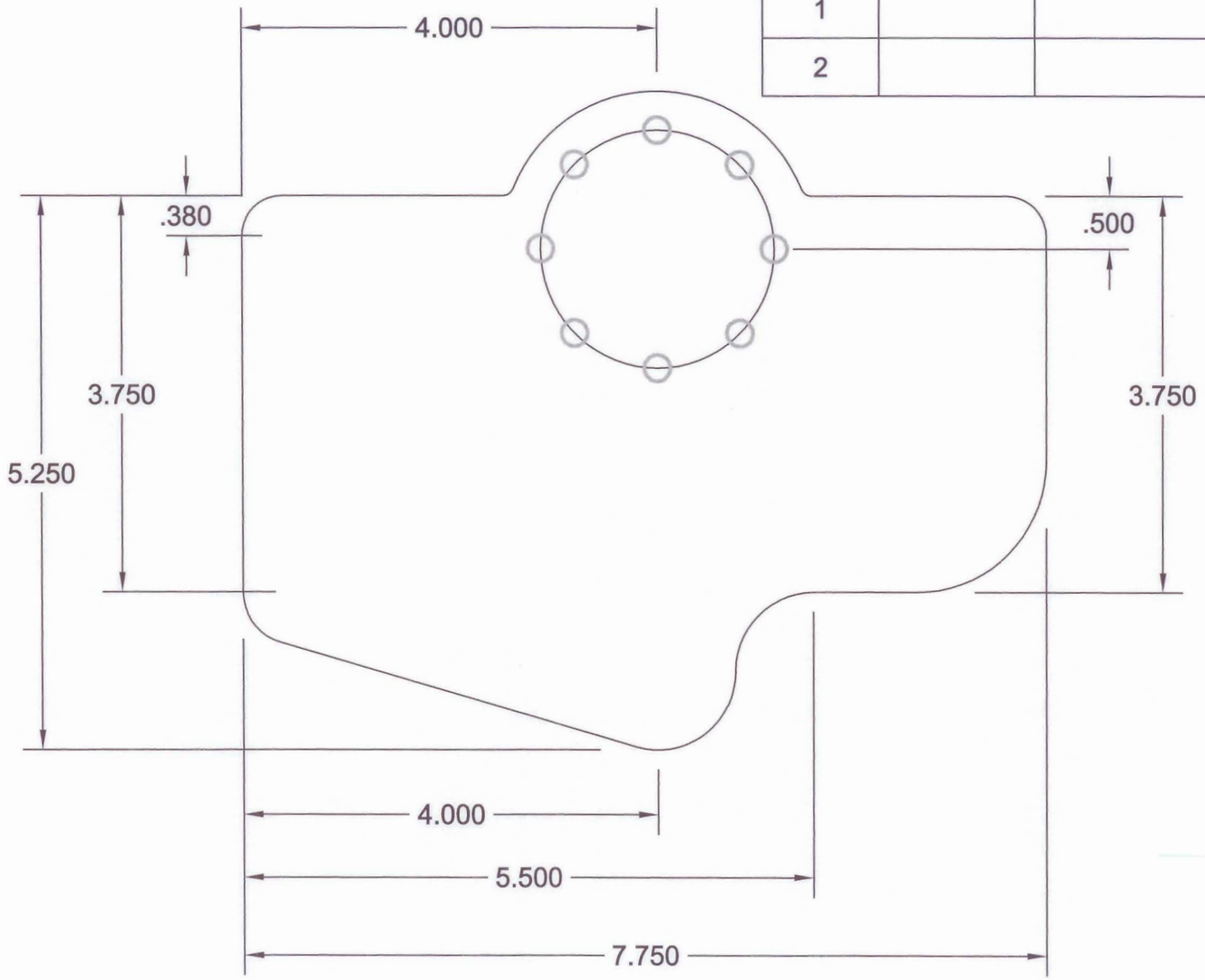

MORRIS COMMUNITY HIGH SCHOOL		TITLE: BLADE2	DWG NO. PO3-13.DWG	
SCALE: 1=1	DATE: 9/5/13	DRAWN BY: KYLE MONK	GRADE:	REV. 0

REV.	DATE:	DESCRIPTION
1		
2		

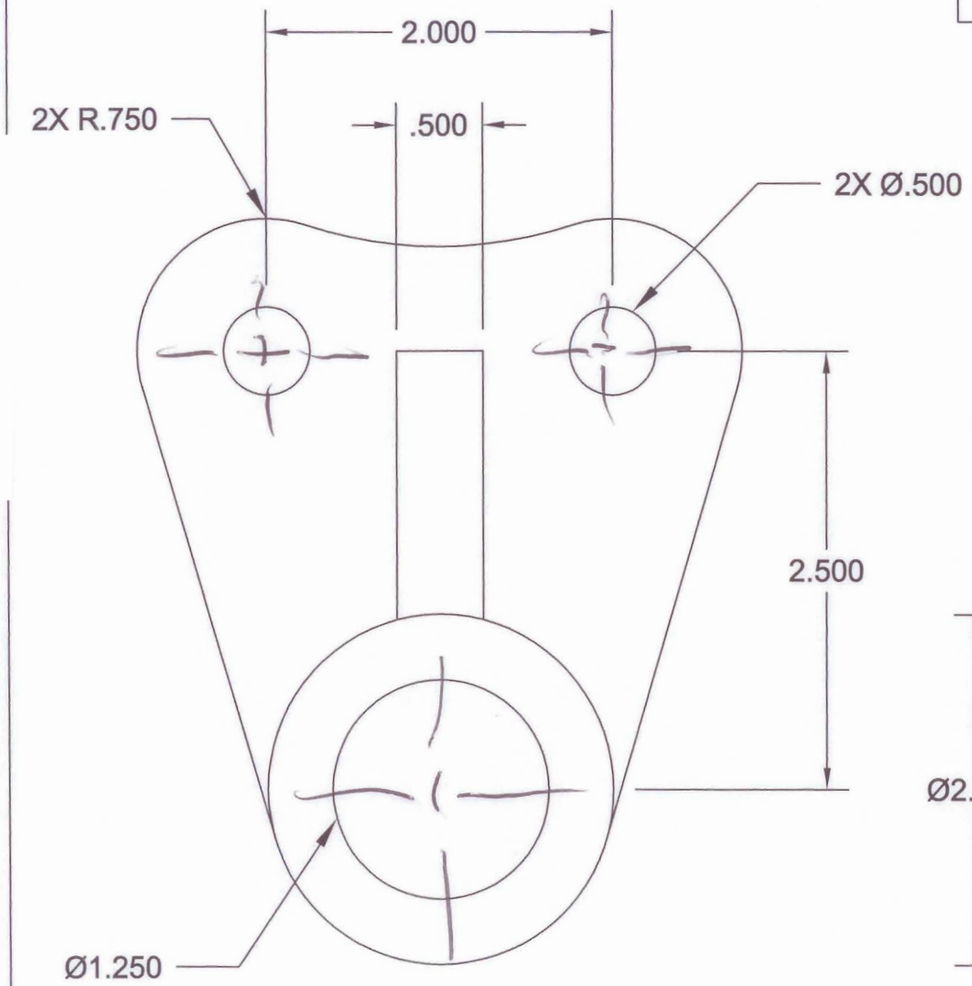

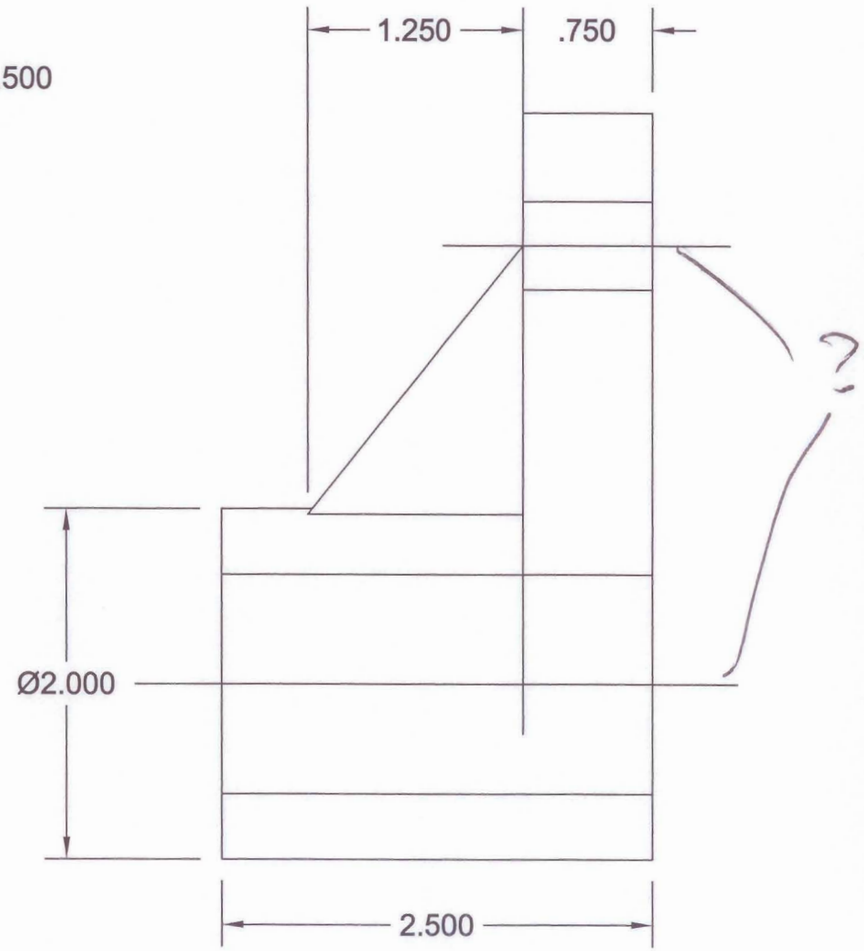

MORRIS COMMUNITY HIGH SCHOOL		TITLE: US GASKET	DWG NO. B101-44.DWG	
SCALE: 1=1.5	DATE: 2/3/14	DRAWN BY: KYLE MONK	GRADE:	REV. 0

REV.	DATE:	DESCRIPTION
1		
2		

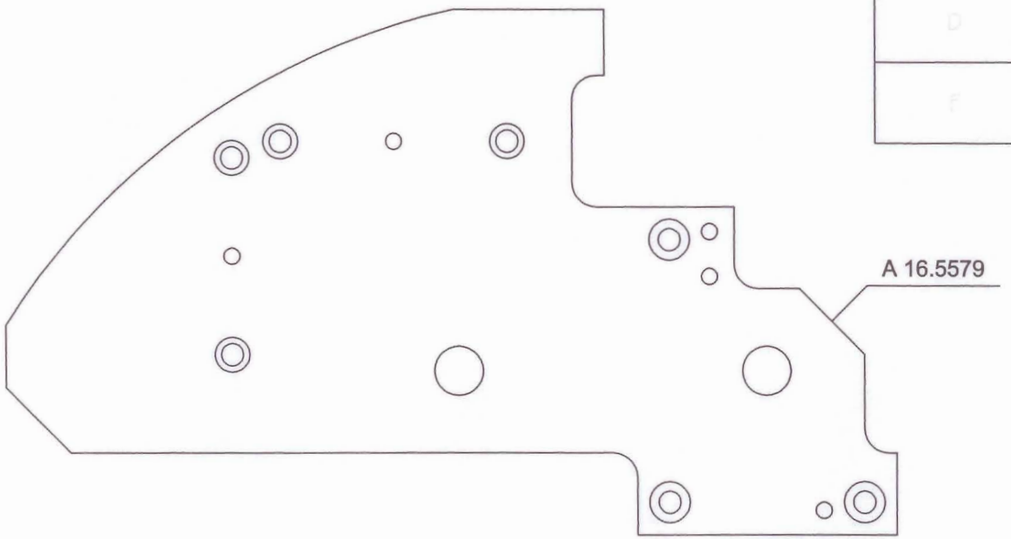

MORRIS COMMUNITY HIGH SCHOOL		TITLE: SHAFT MOUNT	DWG NO. B101-13.DWG	
SCALE: 1=1	DATE: 2/6/14	DRAWN BY: KYLE MONK	GRADE:	REV. 0

REV.	DATE:	DESCRIPTION
1		
2		

HOLE	DESCRIPTION	QTY
A	Ø .125 THRU	4
B	Ø .375 THRU	2
C	8-32 UNC -2B	1
D	Ø .149 Ø .266 CBORE X .136 DP	4
E	Ø .171 Ø .312 CBORE X .164 DP	2

MORRIS COMMUNITY HIGH SCHOOL		TITLE: FINAL EXAM NUMBER 3	DWG NO. PO3-13.DWG	
SCALE: 3/4=1	DATE: 1/22/14	DRAWN BY: KYLE MONK	GRADE:	REV. 0

REV.	DATE:	DESCRIPTION
1		
2		

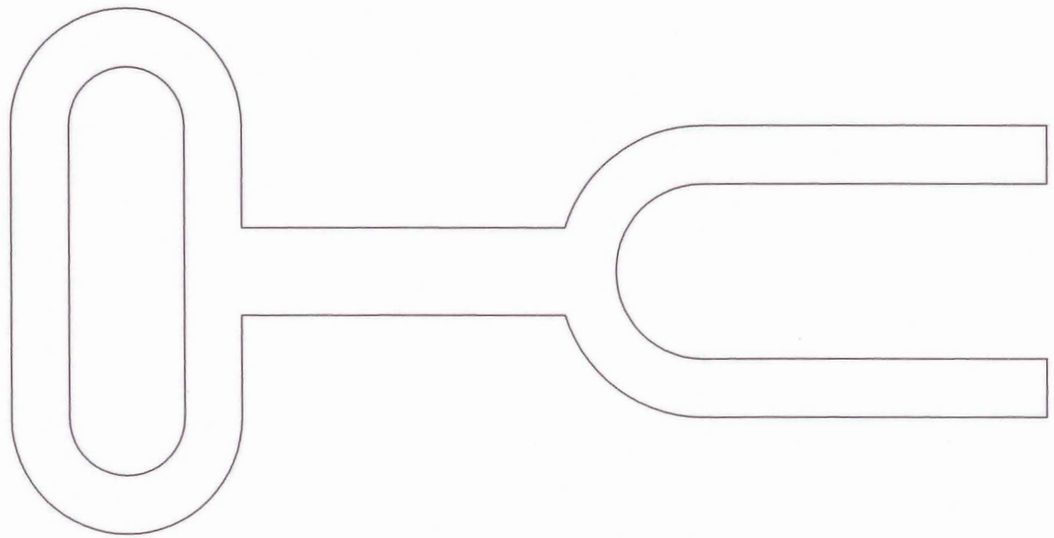

Dims?

TOTAL AREA= 14.79 SQ. INCHES
PERIMETER= 34.67 INCHES
TOTAL AREA= 11.250 SQ. INCHES (MINUS SLOT)

MORRIS COMMUNITY HIGH SCHOOL		TITLE: ADJUSTING FORK	DWG NO. ADJ. FORK.DWG	
SCALE: 1=1.5	DATE: 12/4/13	DRAWN BY: KYLE MONK	GRADE:	REV. 0

REV.	DATE:	DESCRIPTION
1		
2		

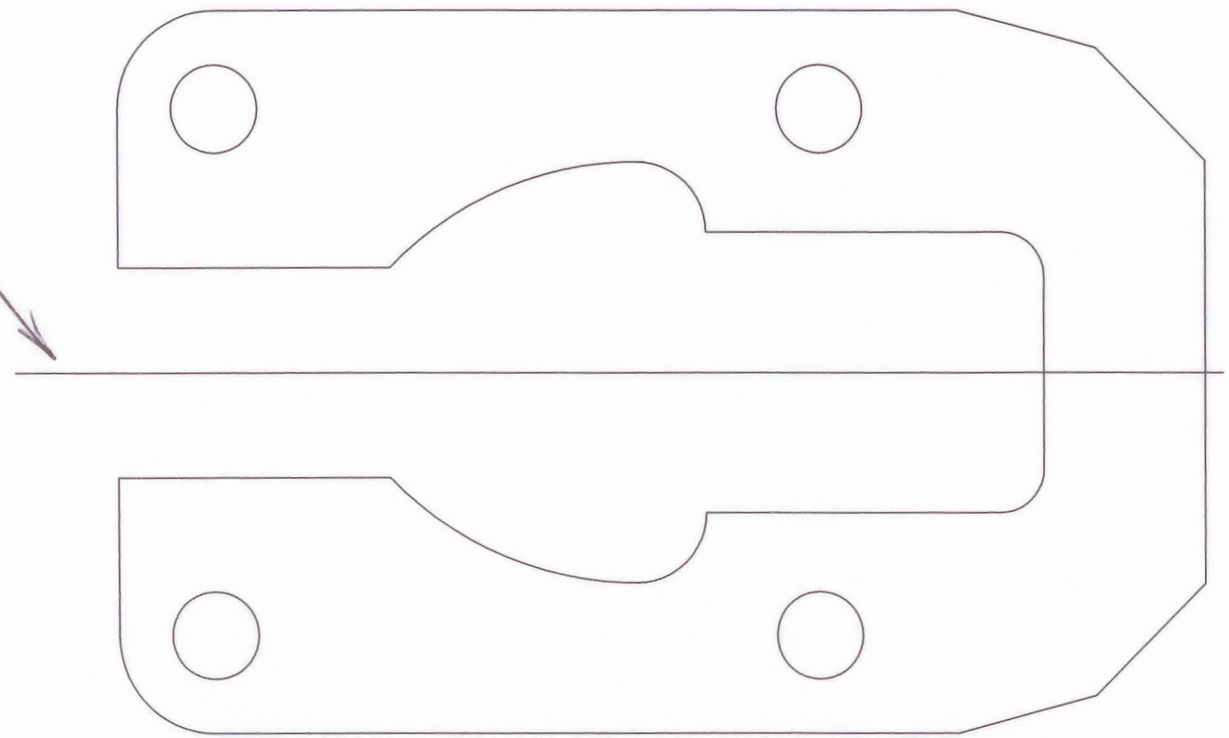

No, Dims

?

THE BEST WAY TO DRAW THIS DRAWING IS TO DRAW EITHER THE TOP HALF OR THE BOTTOM HALF. ONCE ONE HALF IS DONE USE THE MIRROR COMMAD AND PUT THE MIRROR LINE IN THE SAME SPOT AS THE RED LINE. DOING SO WILL THEN COMPLETE THE OBJECT.

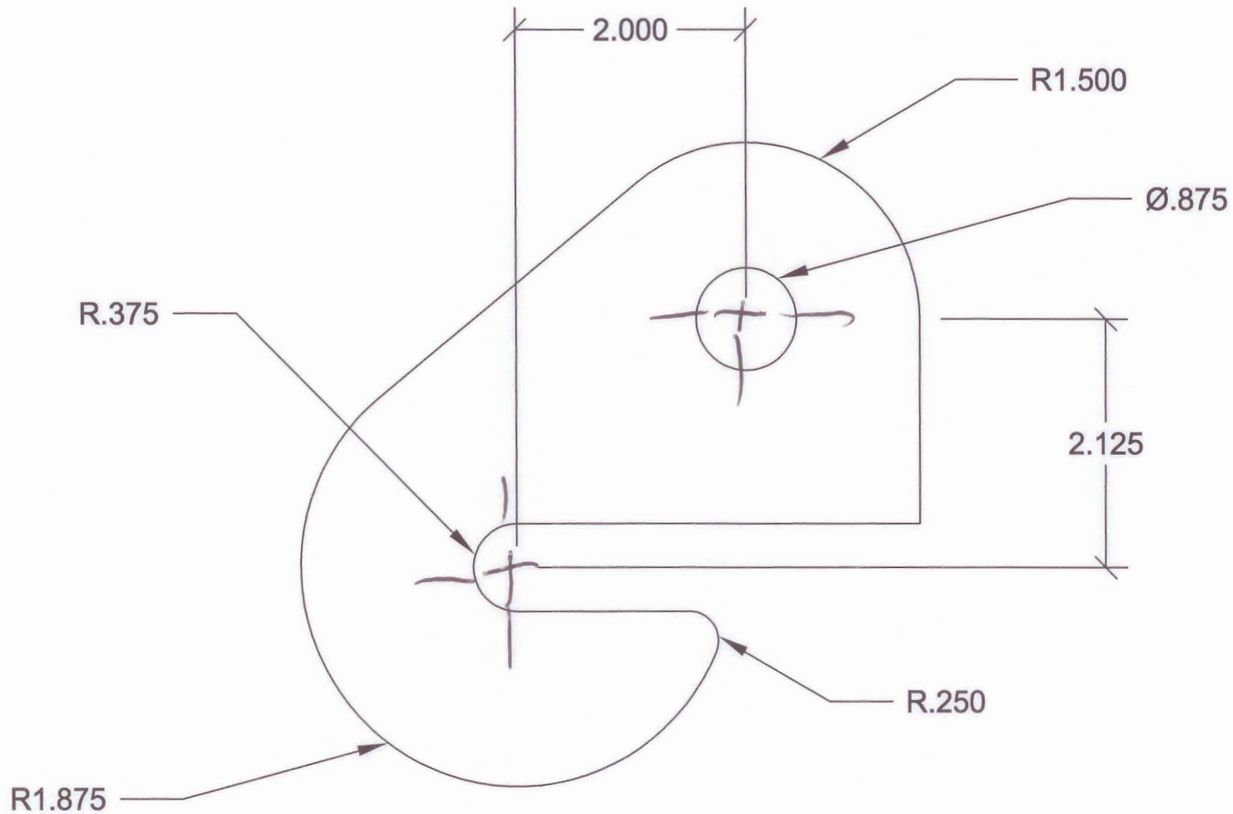

MORRIS COMMUNITY HIGH SCHOOL		TITLE: LATCH PLATE (BUILD)	DWG NO. LATCH PLATE.DWG	
SCALE: 1=1	DATE: 10/7/13	DRAWN BY: KYLE MONK	GRADE:	REV. 0

REV.	DATE:	DESCRIPTION
1		
2		

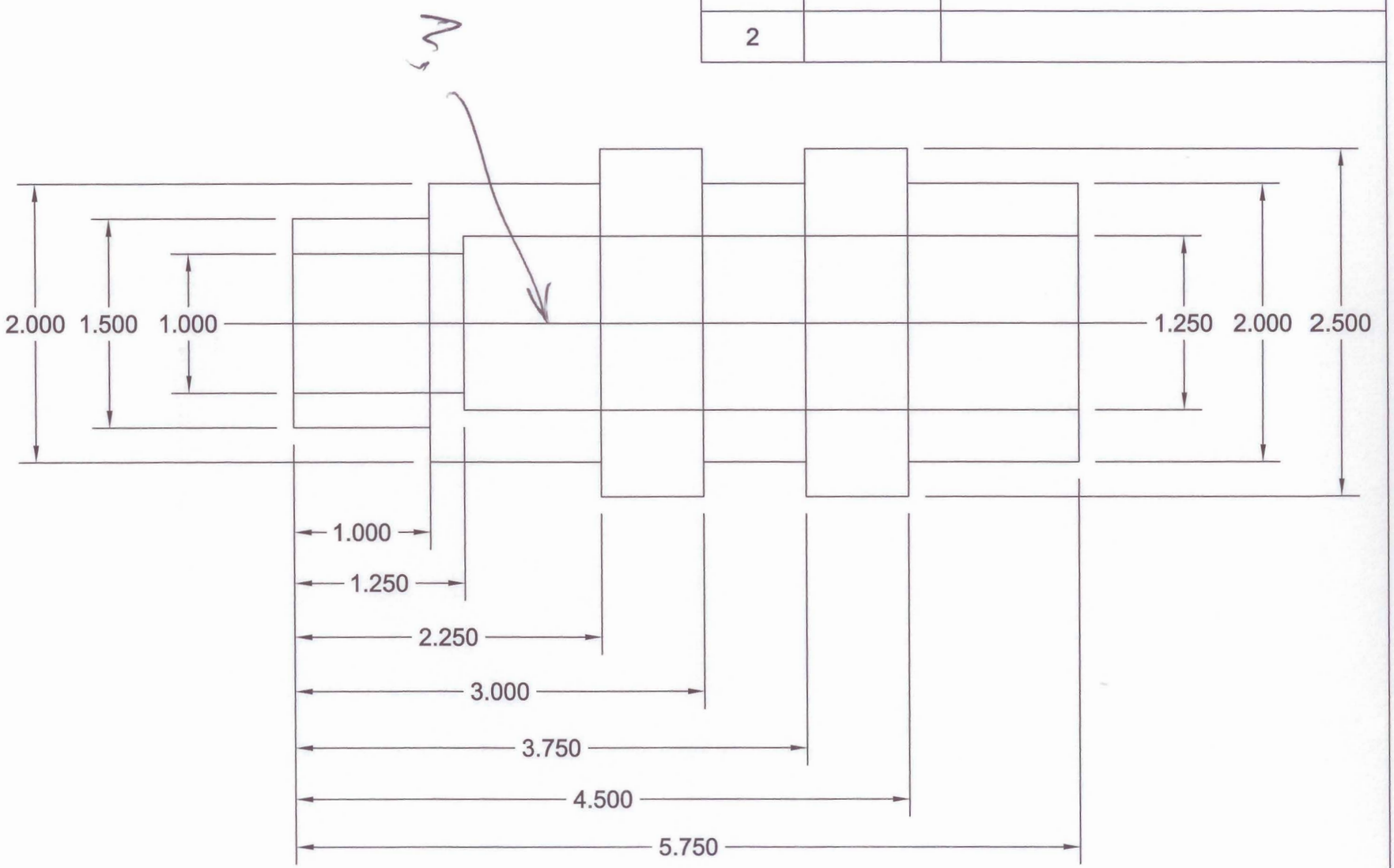

MORRIS COMMUNITY HIGH SCHOOL		TITLE: COVER PLATE	DWG NO. B101-31.DWG	
SCALE: 1=1.5	DATE: 1/24/14	DRAWN BY: KYLE MONK	GRADE:	REV. 0

REV.	DATE:	DESCRIPTION
1		
2		

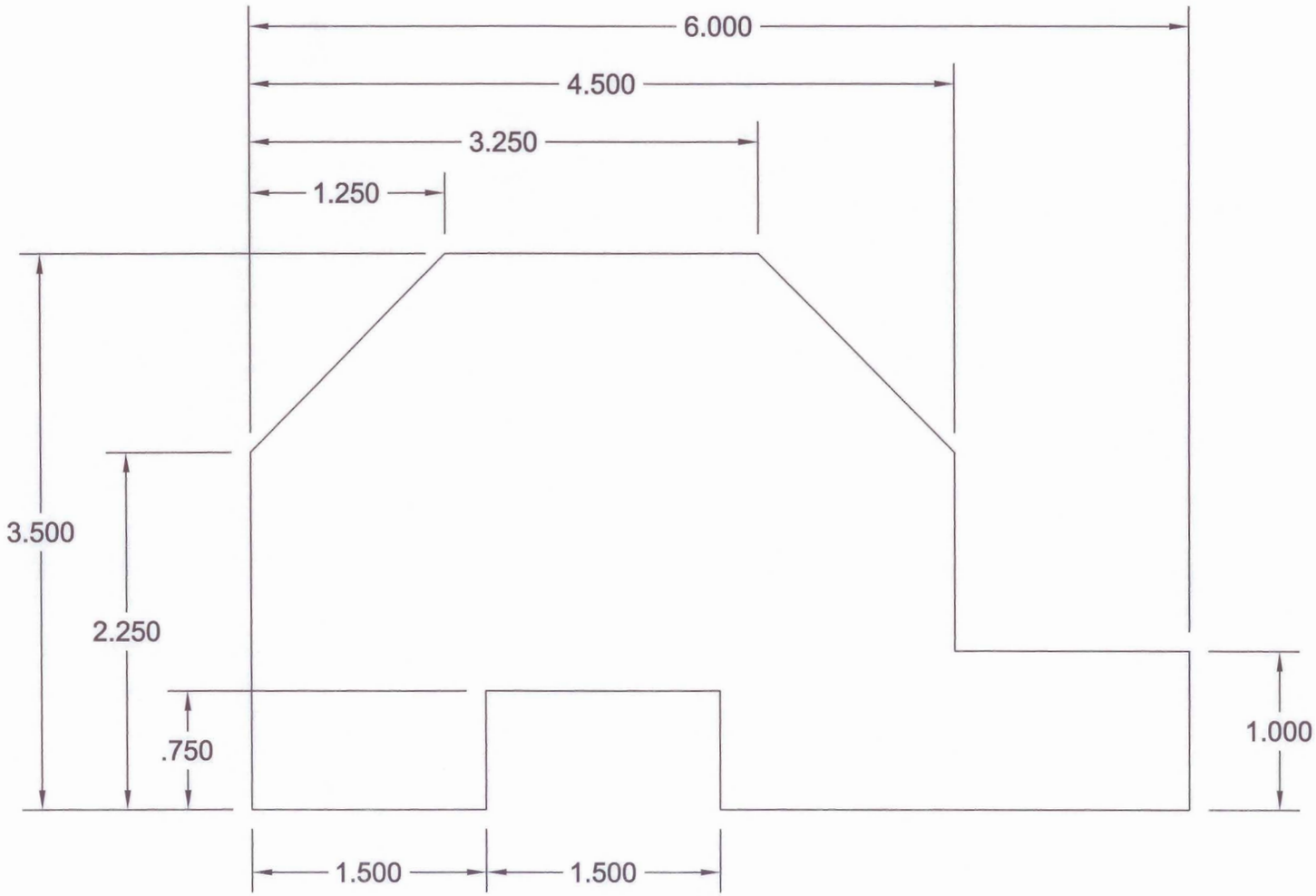

MORRIS COMMUNITY HIGH SCHOOL		TITLE: FEED SHAFT	DWG NO. B101-01.DWG	
SCALE: 1=1	DATE: 1/30/14	DRAWN BY: KYLE MONK	GRADE:	REV. 0

REV.	DATE:	DESCRIPTION
1		
2		

MORRIS COMMUNITY HIGH SCHOOL		TITLE: PLATE NO. 1 W/DIMS (BONUS)	DWG NO. B101-19.DWG	
SCALE: 1=1	DATE: 1/30/14	DRAWN BY: KYLE MONK	GRADE:	REV. 0